Name: _____ Date: _____
Section: _____ Score: _____

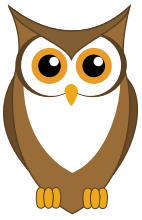

Kindergarten Subtraction Worksheet

Cross out the correct number of circles to solve each subtraction.

5 - 2 = _____	○ ○ ○ ○ ○
3 - 2 = _____	○ ○ ○
4 - 1 = _____	○ ○ ○ ○
3 - 1 = _____	○ ○ ○
5 - 1 = _____	○ ○ ○ ○ ○
4 - 2 = _____	○ ○ ○ ○

Copyright © Worksheetsforall.com